Blast Off!

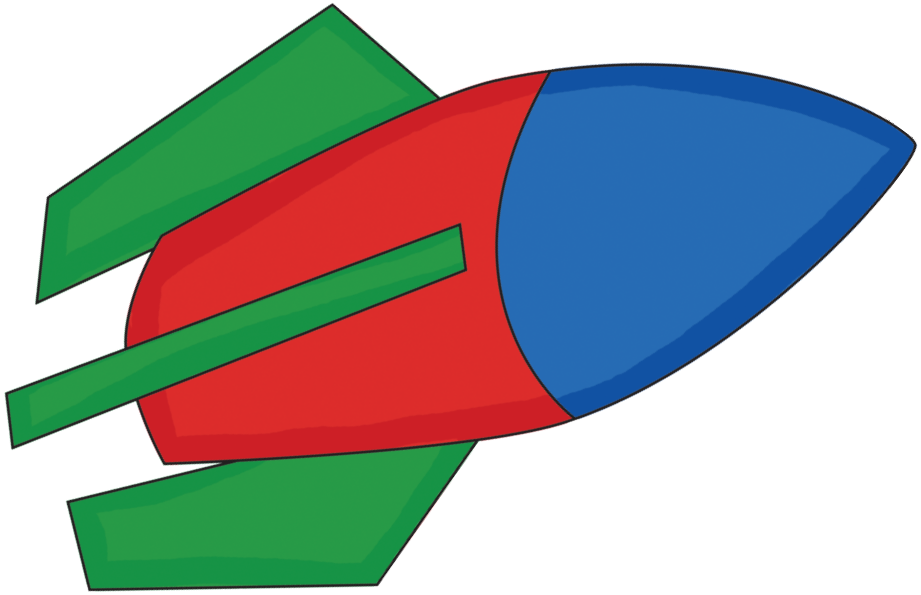

Students practice counting backward from 10 using this center activity!

©Jessica Benson

10	9	8	7	6	5

4	3	2	1	0

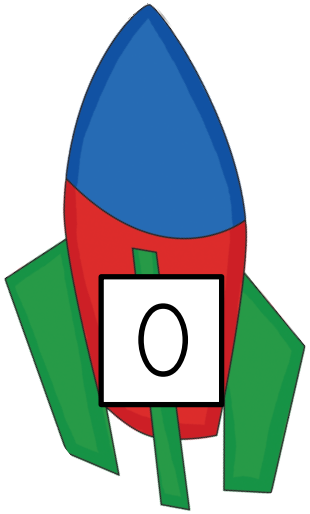
0

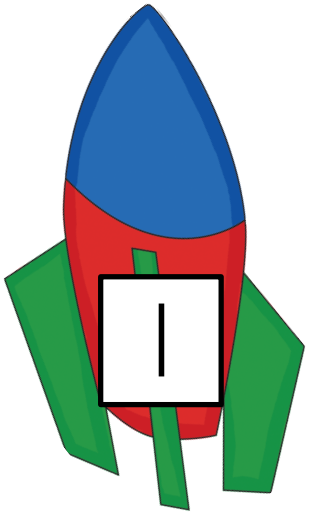
1

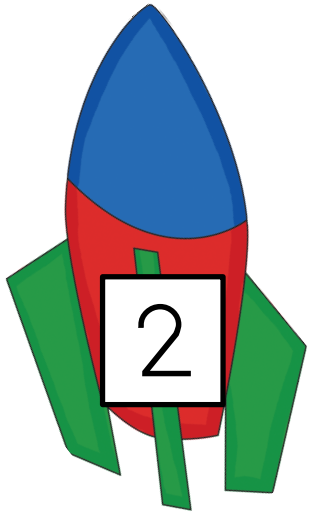
2

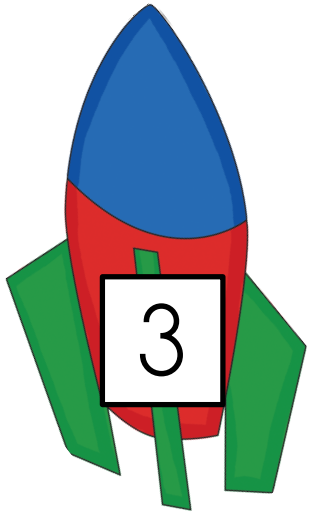
3

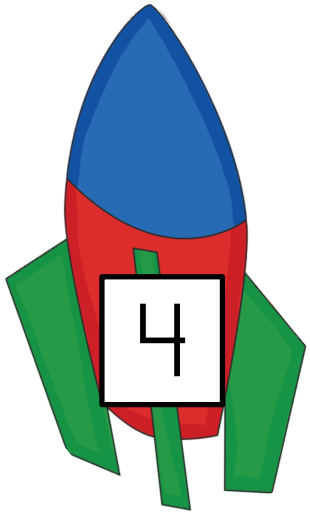
4

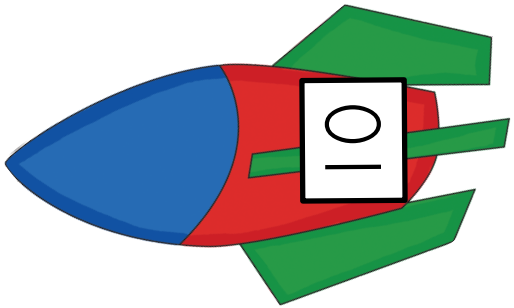
10

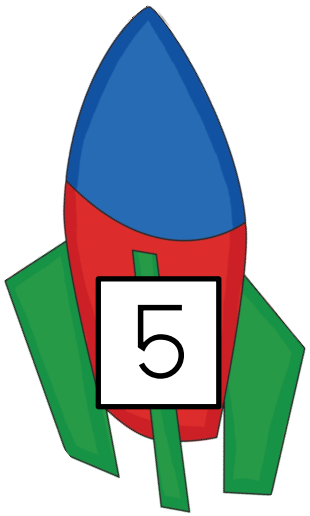
5

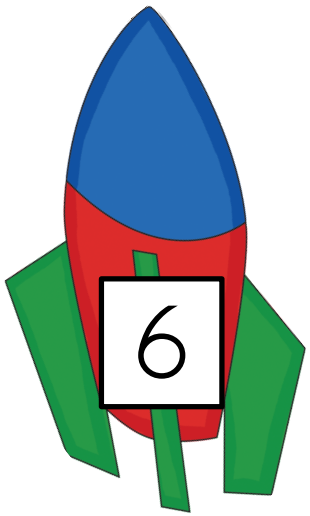
6

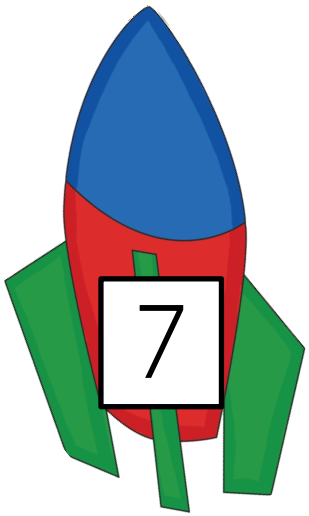
7

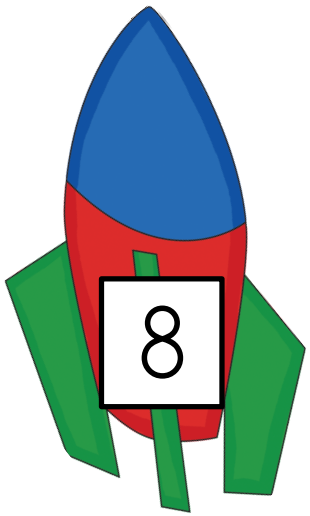
8

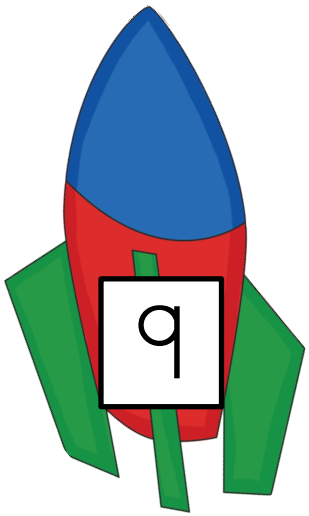
9

Name _____

Blast Off!

Trace the numbers.

10	9	8	7	6	5	4	3	2	1	0

Fill in the missing numbers.

10		8		6	5			2		0

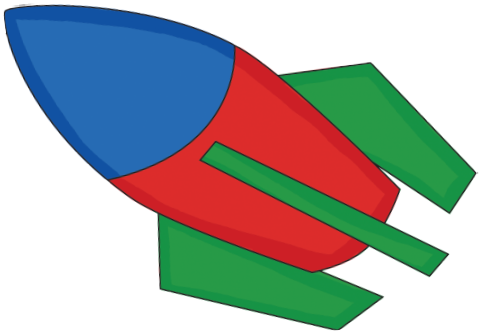

Count backward from 10 and write the numbers.

©Jessica Benson

Thank you for downloading this center activity! Be sure to check my blog for more resources and freebies. ☺

thelittlestscholars.blogspot.com

Contact me
missjessicabenson@gmail.com

Clipart by:
Scrappin Doodles

©Jessica Benson